Mentor Guru

Class 1 Maths Magic

Chapter 12: Money Exercise QA

Question 1.
Make the given amount using different combination of coins:

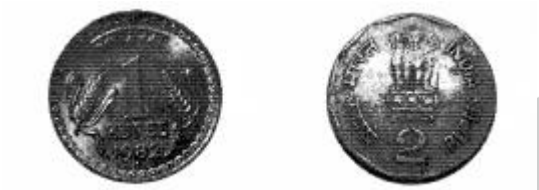

Answer.

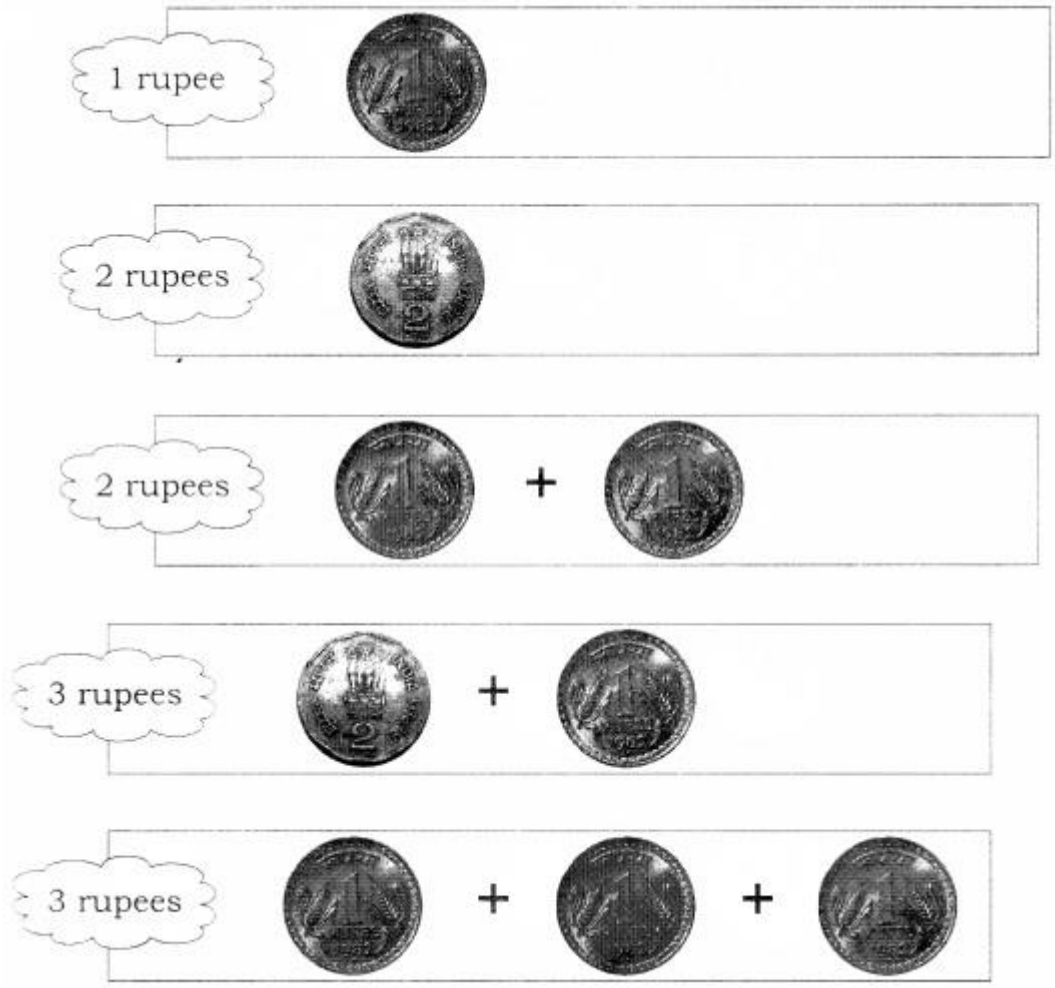

Question 2.

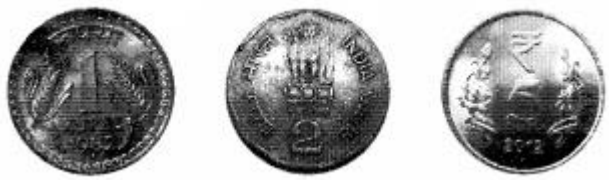

Make the given amount using different combination of coins :

Answer :

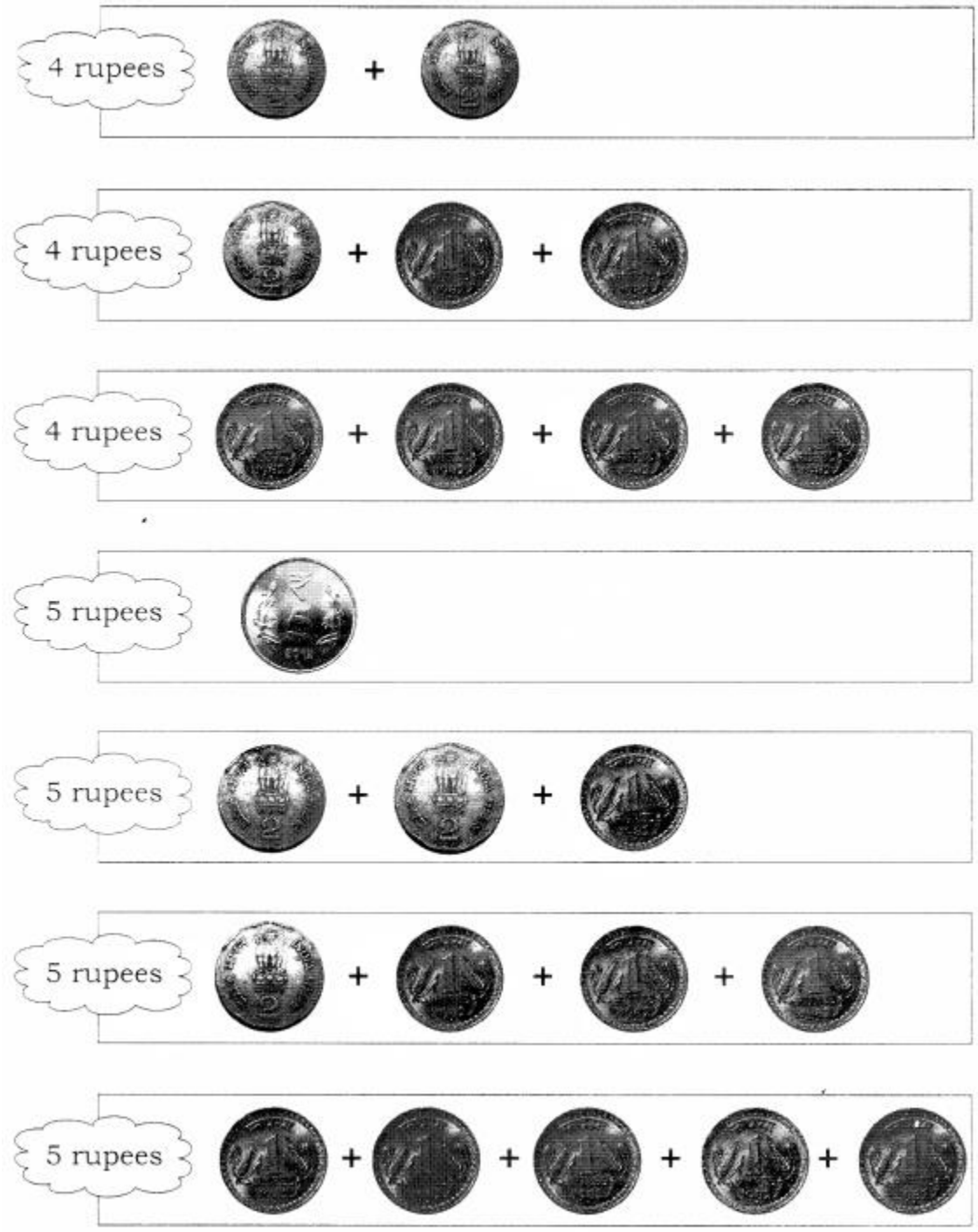

Question 3.
Make the given amount using different combination of coins.

Answer.

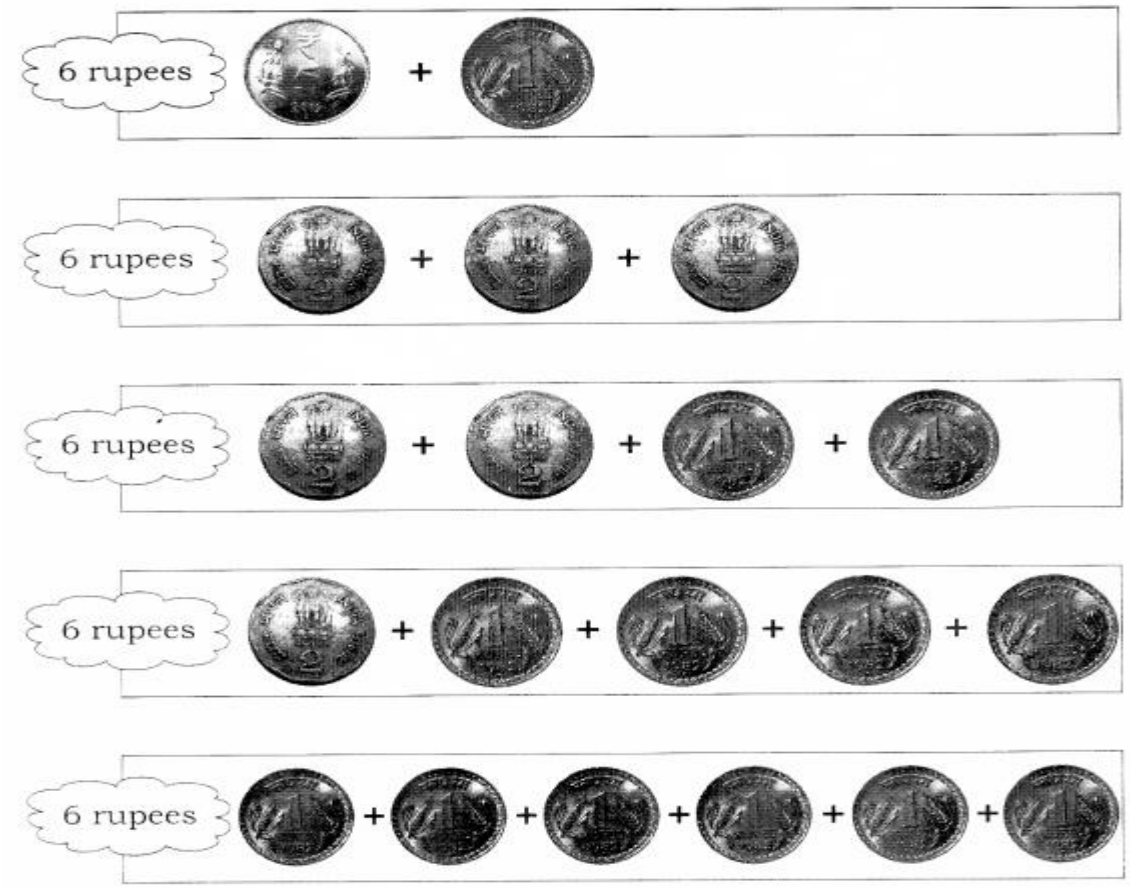

Question 4.
Discuss with your friend and guess the price :
Answer.

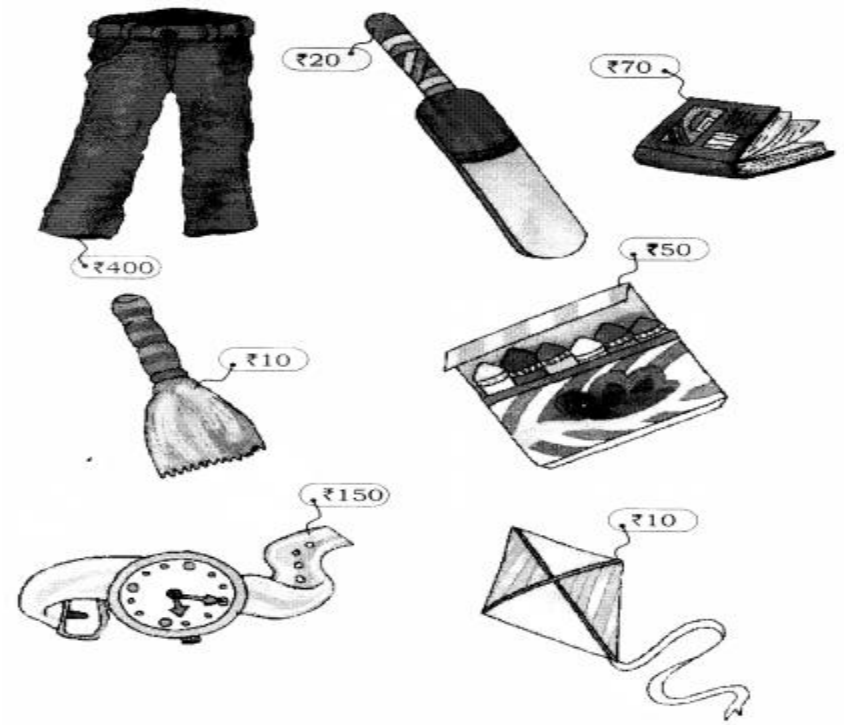