




Mentor Guru

Class 1 Maths Magic

Chapter 7: Measurement Exercise QA


NCERT Textbook: Longer-Shorter



Question 1.

Tick (✓) the Longer.

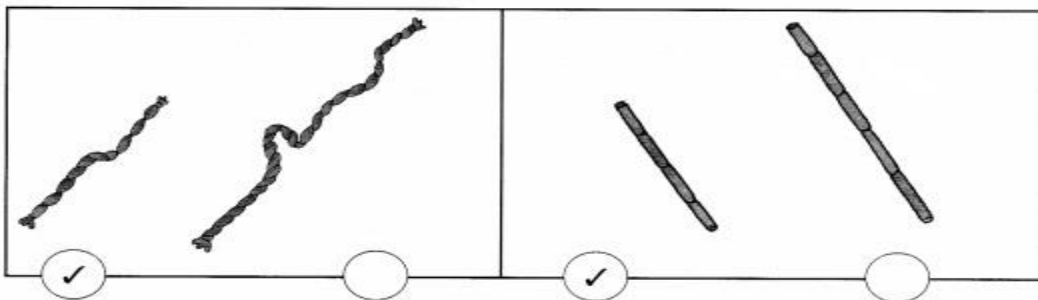
Answer.



Question 2.

Tick (✓) the Shorter.

Answer.





Longest – Shortest



Question 1.

Tick (✓) the Longest.


Answer.




Question 2.

Tick (✓) the Shortest

Answer.




Taller – Shorter



Question 1.

Tick (✓) the Taller.

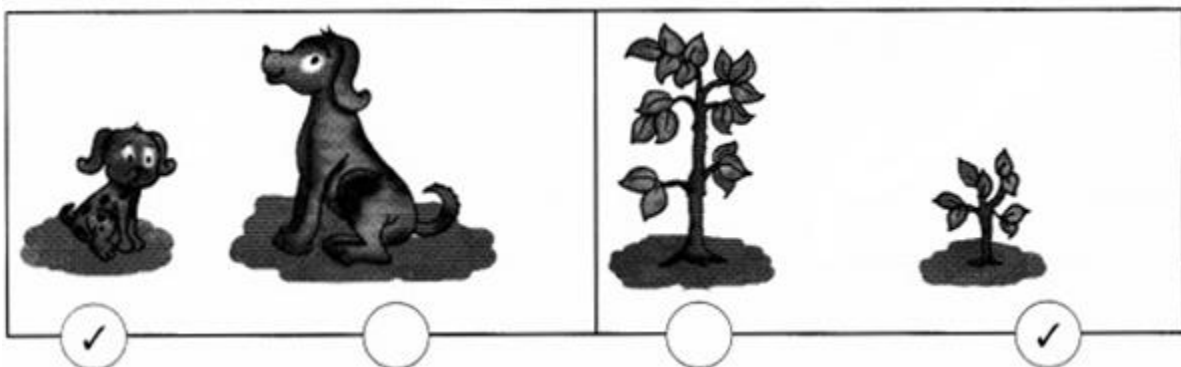
Answer.




Question 2.

Tick (✓) the Shorter.

Answer.




Tallest – Shortest



Question 1.

Tick (✓) the Tallest.


Answer.




Question 2.

Tick (✓) the Shortest.

Answer.



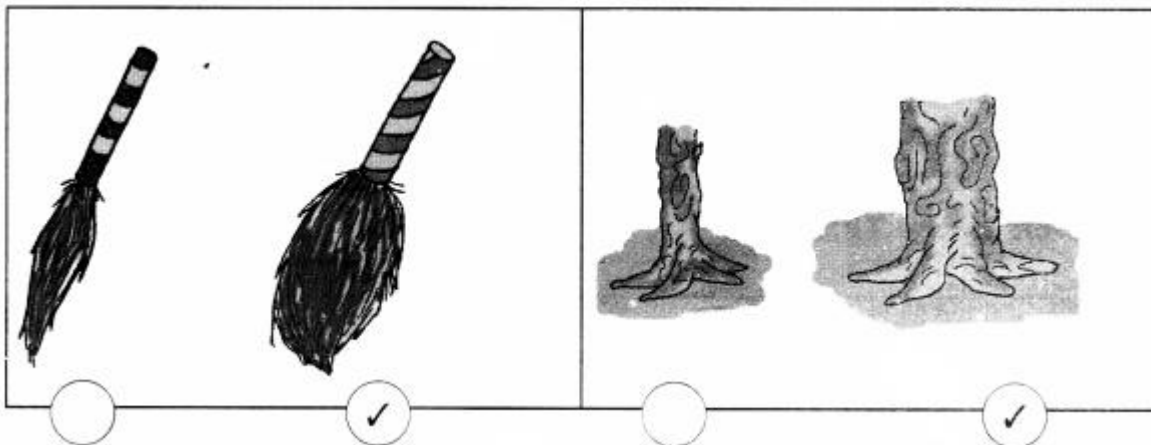
Thicker – Thinner



Question 1.

Tick (✓) the Thicker.

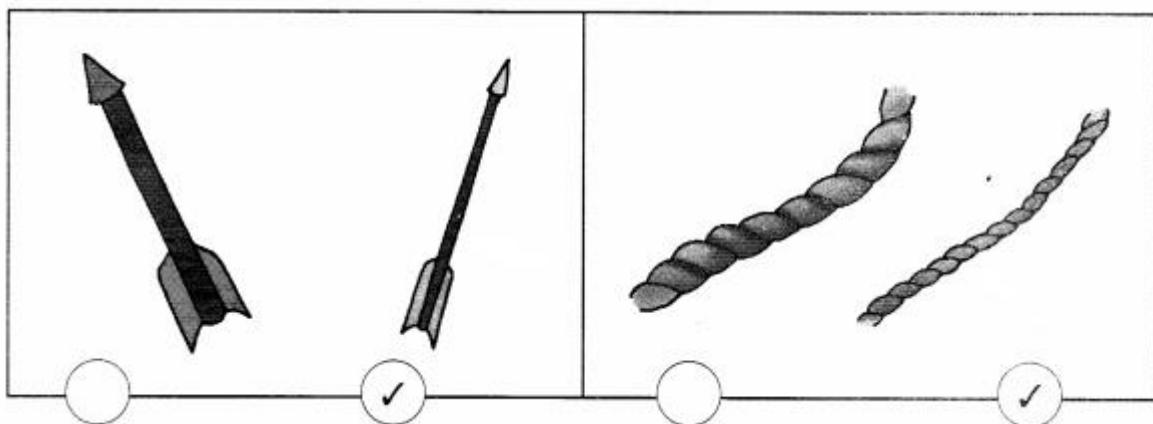
Answer.





Question 2.

Tick (✓) the Thinner.

Answer.




Thickest – Thinnest



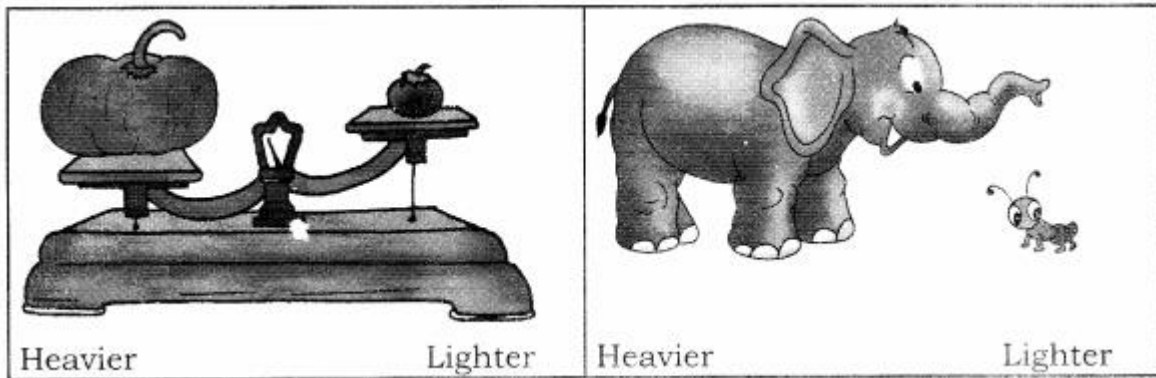
Question 1.
Tick (✓) the Thickest.
Answer.



Question 2.
Tick (✓) the Thinnest.
Answer.



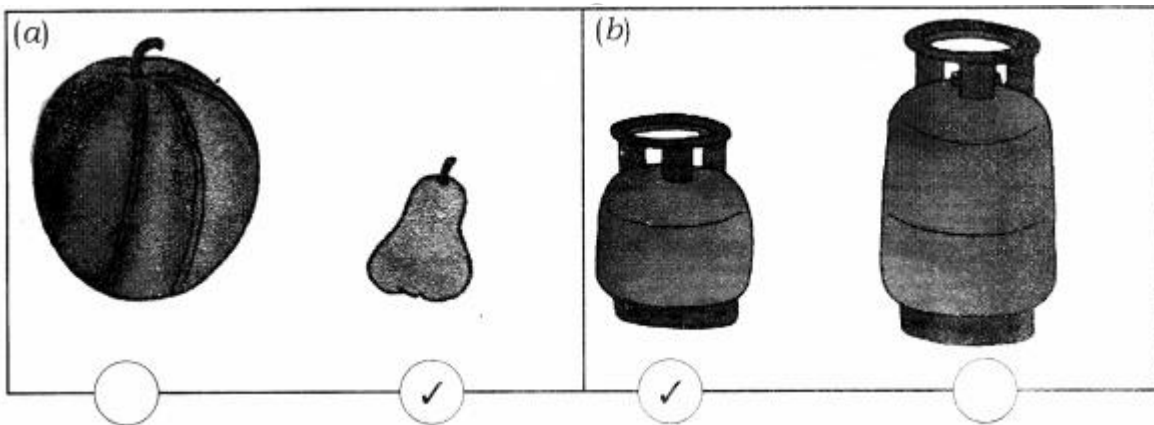
Heavier – Lighter



Question 1.

Tick (✓) the Lighter.

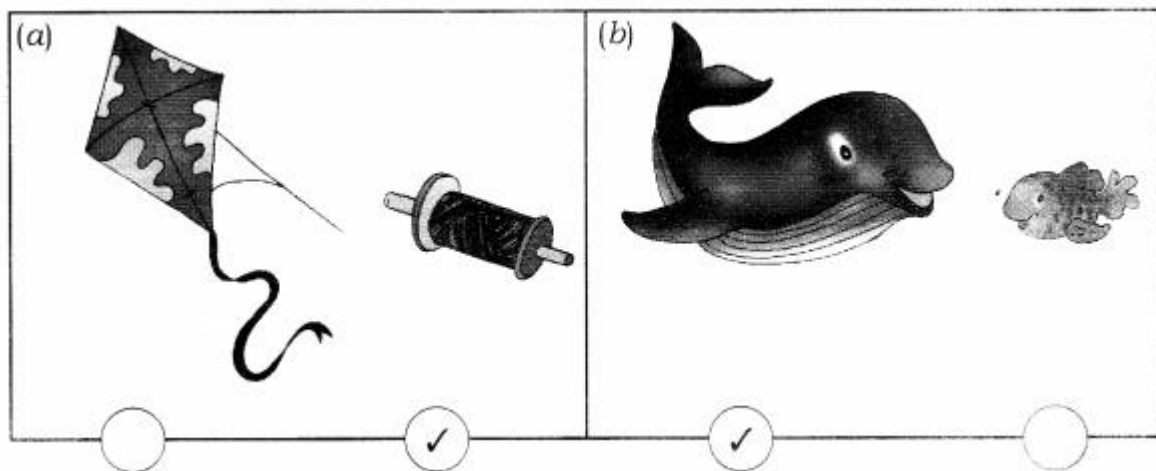
Answer.




Question 2.

Tick (✓) the Heavier.

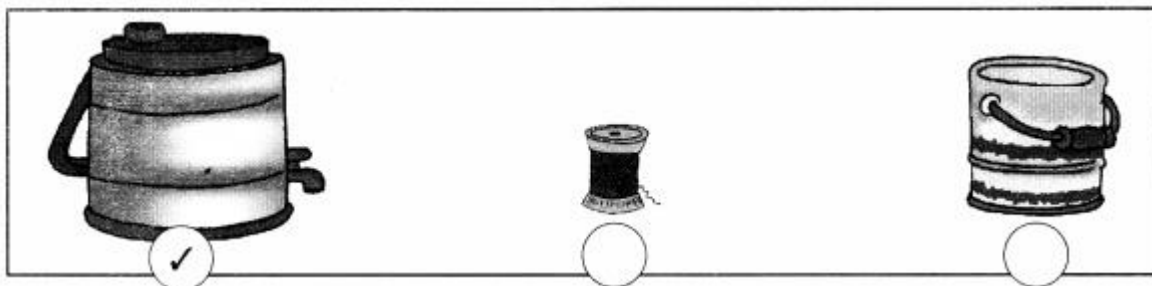
Answer.



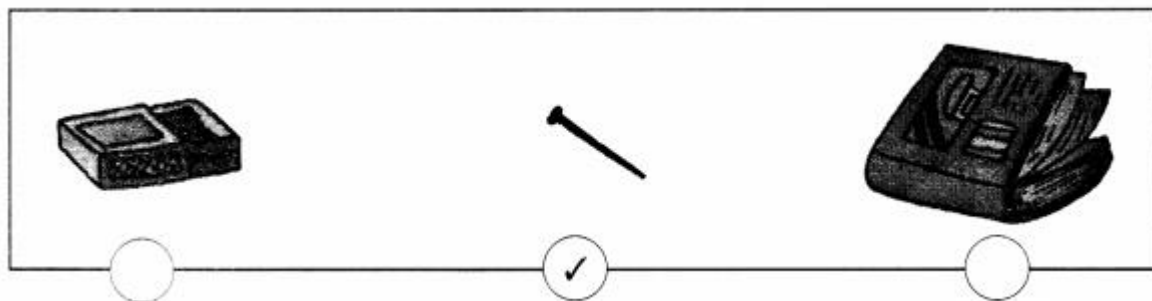
Heaviest – Lightest




Question 1.
Tick (✓) the Heaviest.
Answer.



Question 2.
Tick (✓) the Lightest.
Answer.



Question 3.
Tick (✓) the Heaviest.
Answer.



Measurement



The book is **3** spans long.



The table is **6** spans long.

Question 1.

Trace your friends's hand span

Answer.




Do it yourself.




--

NCERT Textbook Page 102

Measure

		
My table is 5 span long.	My pencil is 2 span long.	My classroom blackboard is 3 pencils long.



Question 1.
Guess the distance
Answer.
The distance is 8 feet.



Mentor Guru