Mentor Guru

Class 1 Maths Magic

## Chapter 9: Data Handling Exercise QA

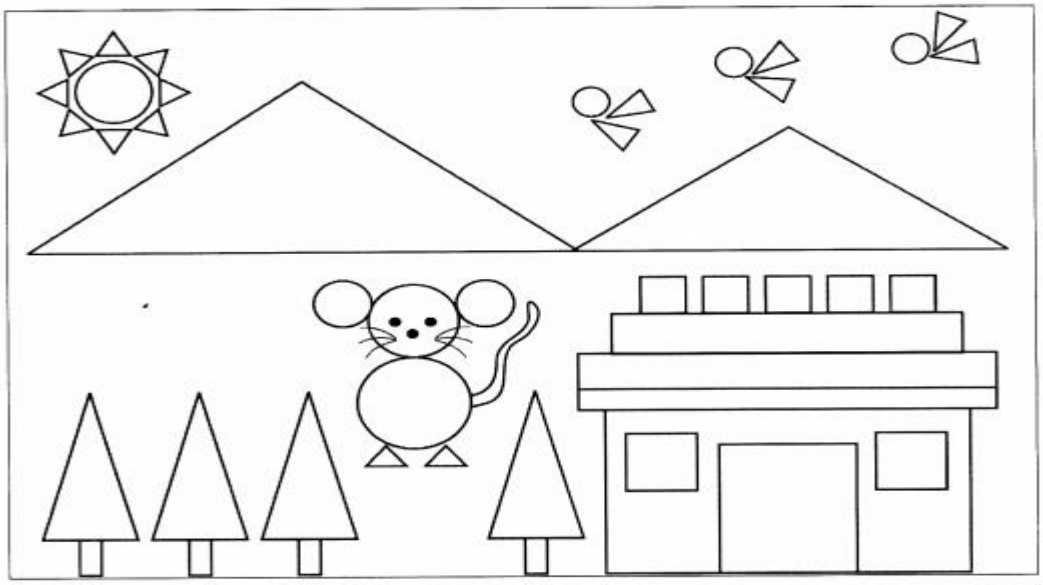

Question 1.
Count the shapes in the above picture.
Answer.

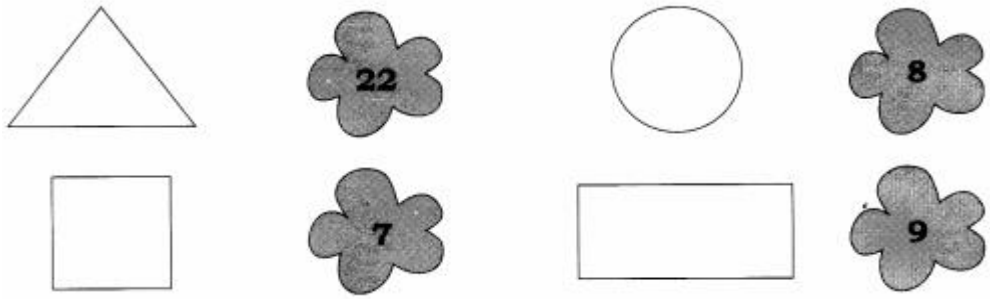


Question 2.
Name the shapes
(a) that occurs the most
Answer.
Triangle

(b) That occurs the least
Answer.
Square

Question 3.

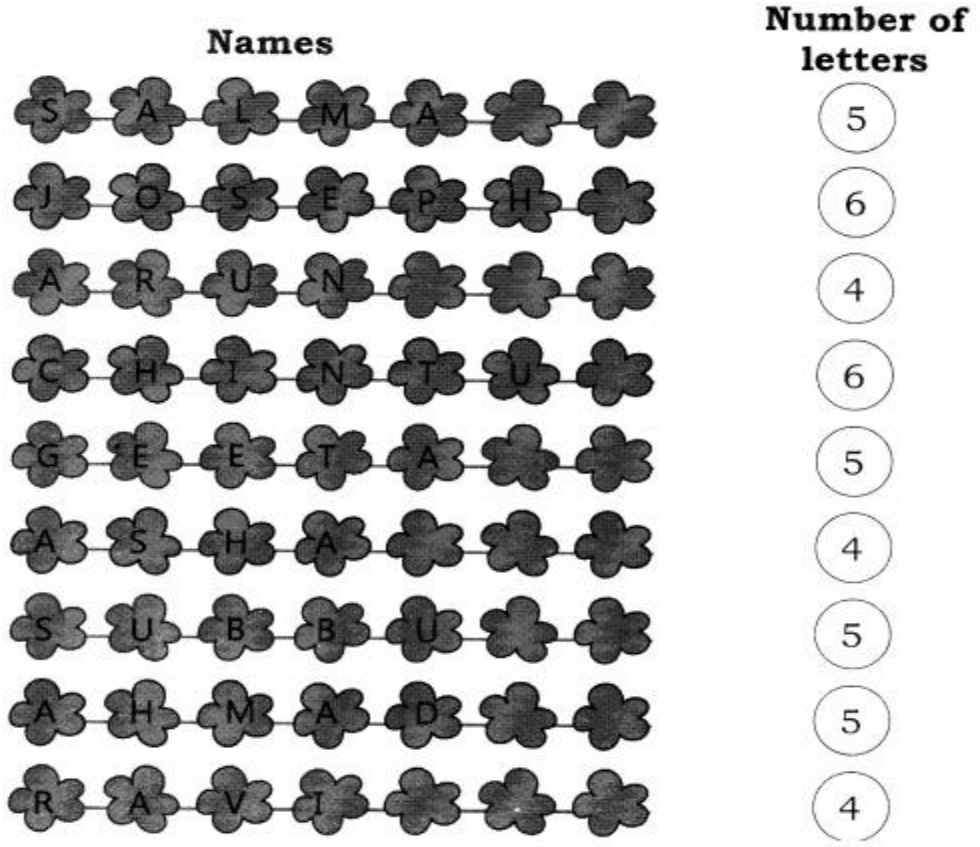

These children are friends.
(a) Count the number of letters in each name-word.
Answer.

(b) How many names have four letters?
Answer.
Three

Mentor Guru

(c) How many names have five letters?
Answer.
Four

(d) How many names have six letters?
Answer.
Two

(e) How many times comes **"S"** in all the names taken together?
Answer.
4

(f) How many times **"A"** comes in all the names taken together?
Answer.
9